K-71

SUMMER

KINDER REVIEW & FIRST GRADE READINESS

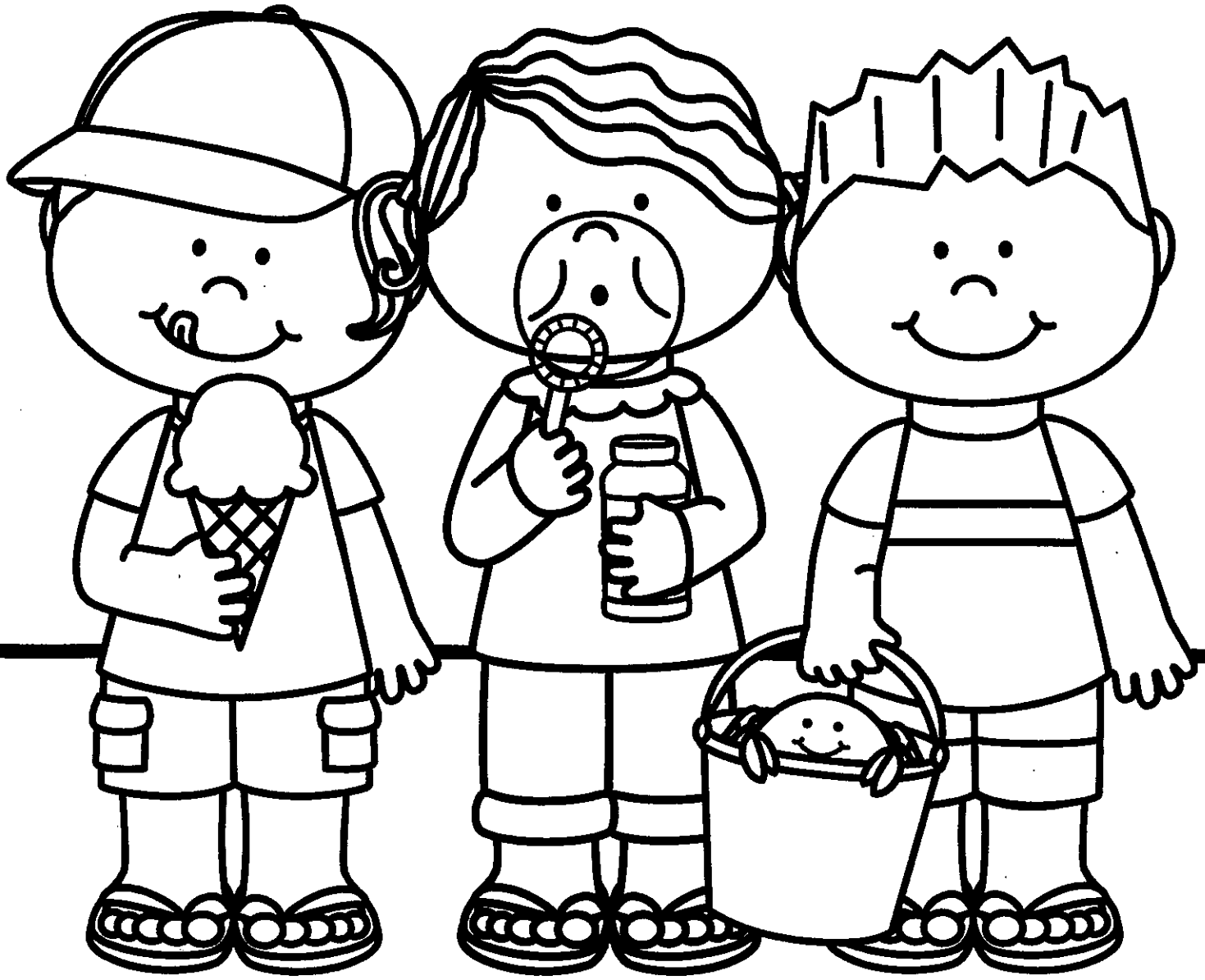

name

©SIMPLYkinder

Numbers 1 – 30

Name: _____

1							8		
				15					
	22								30

name

©SIMPLY Kinder

Beach Numbers

Read and circle the correct number.

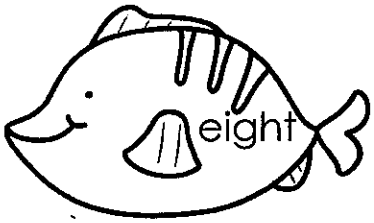

3 8 2

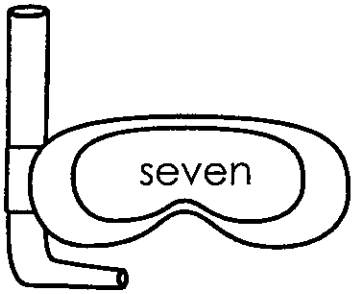

7 1 9

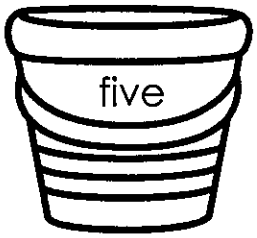

4 6 5

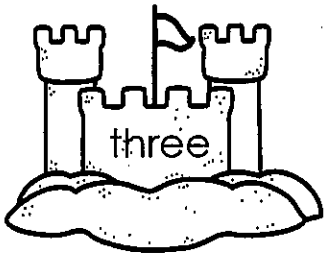

5 10 3

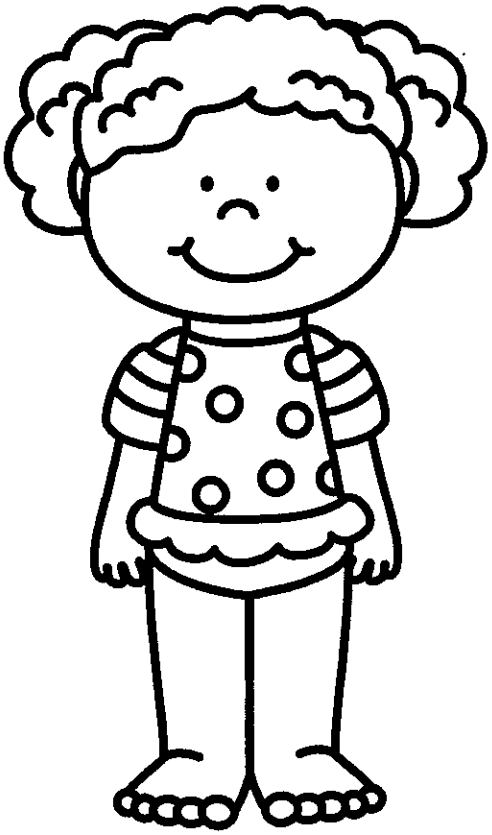

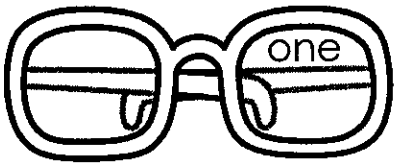

1 6 9

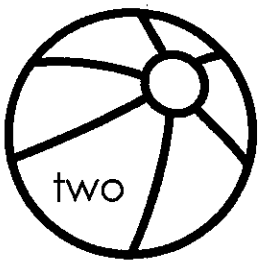

10 4 2

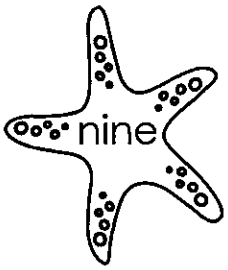

3 9 2

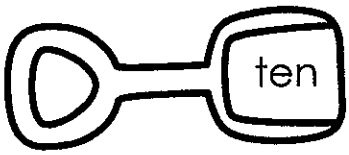

10 2 8

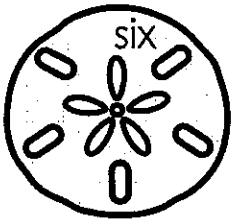

6 7 4

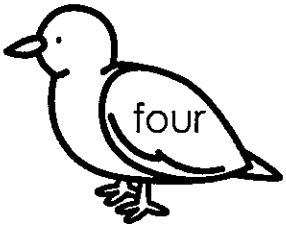

10 4 3

name

©Simply Kinder

Popsicle Count

Read the number and fill in the ten frame to match.

12

19

14

17

15

20

18

11

Flying High With Shapes

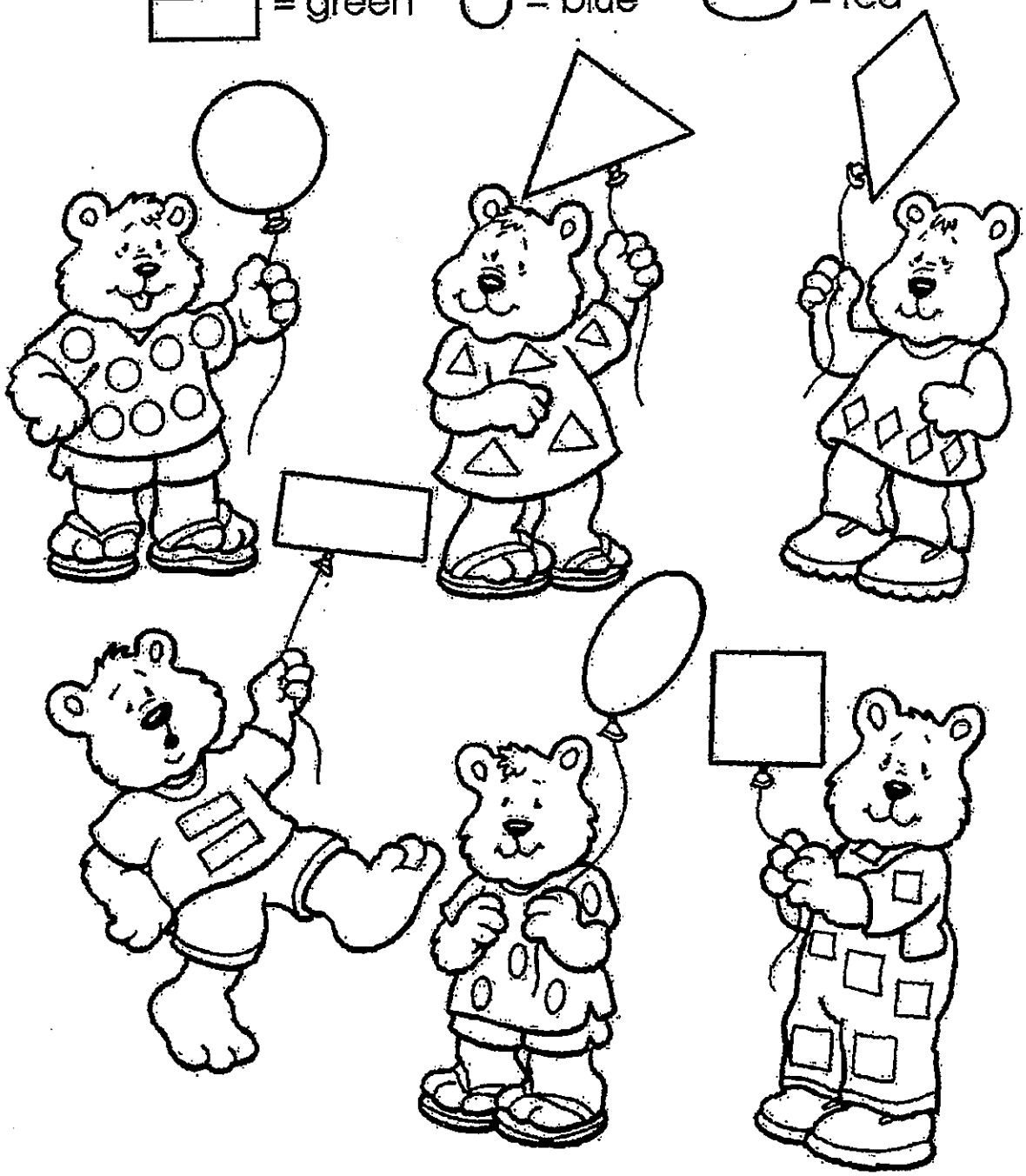

Color. ◇ = purple □ = yellow △ = orange
▭ = green ○ = blue ⬭ = red

Scholastic Success With: Numbers & Concepts © Scholastic Teaching Resources

name

©SIMPLY kinder

3D SHAPES

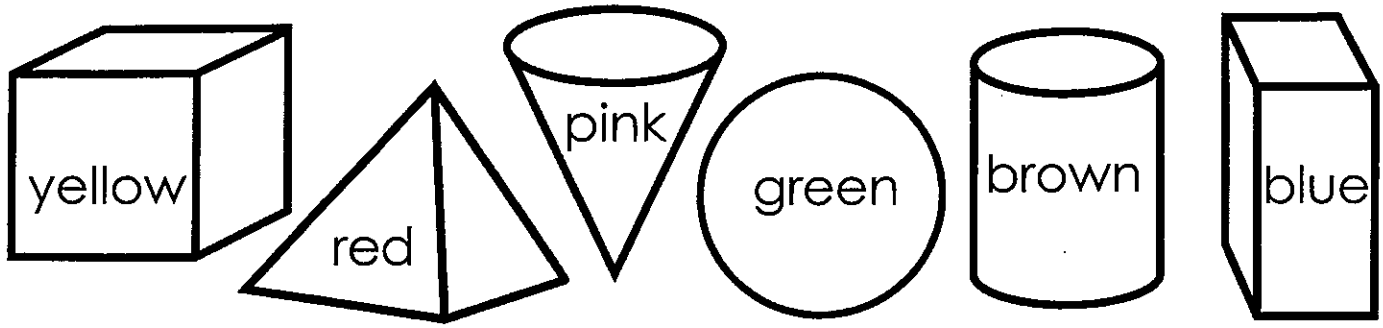

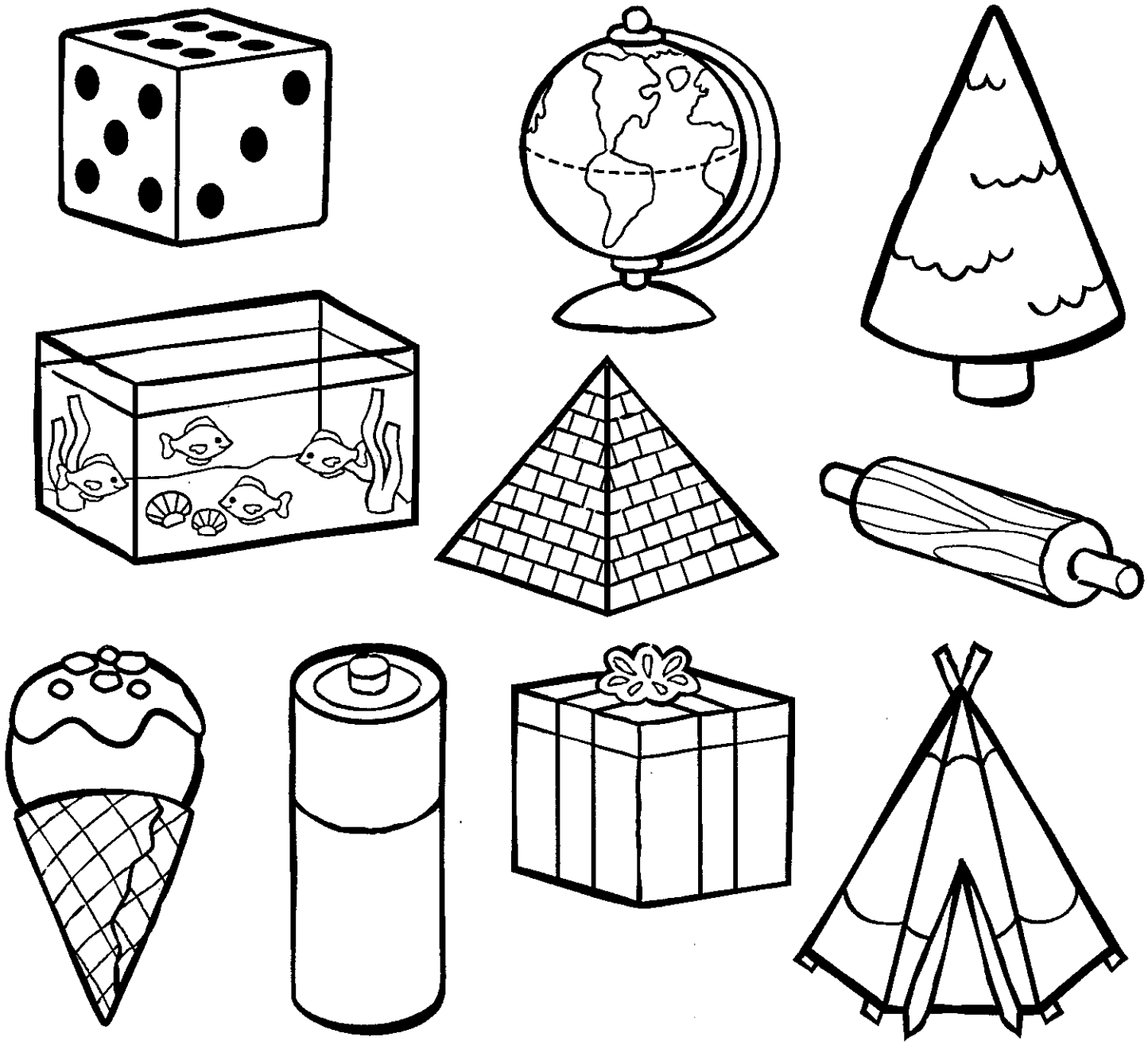

Color the objects the color indicated on the key.

Name

©SIMPLE MILLAGE

MORE FISH - LESS FISH

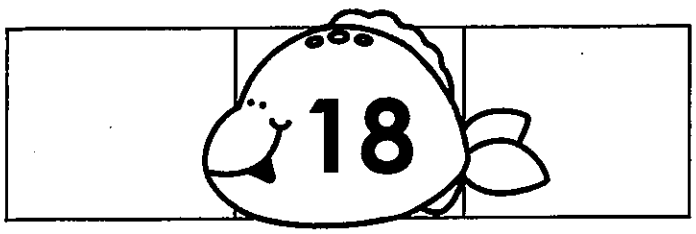

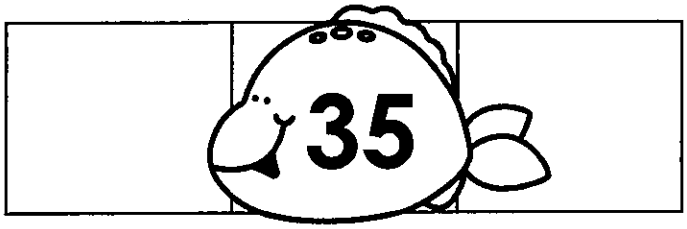

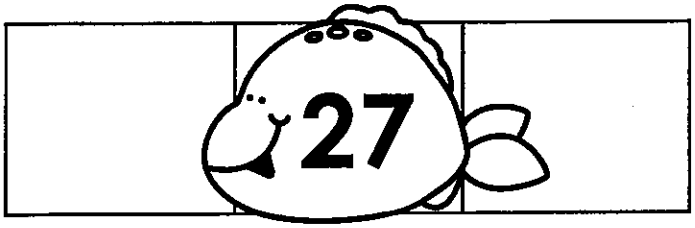

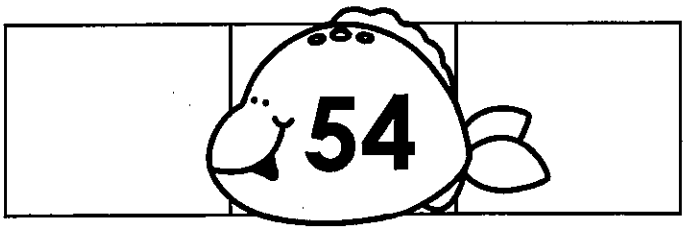

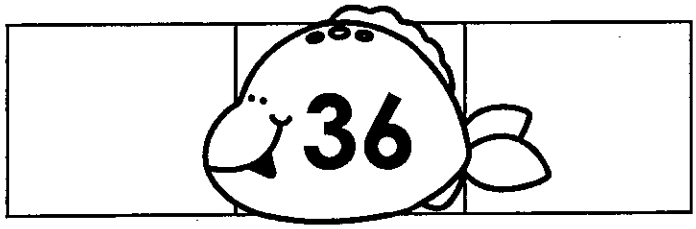

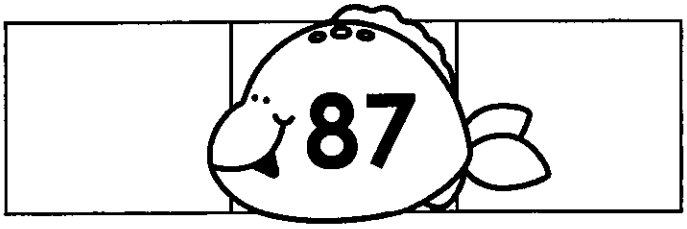

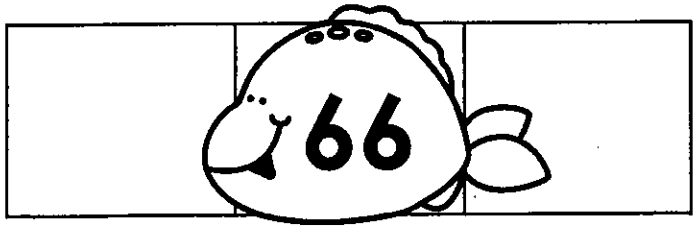

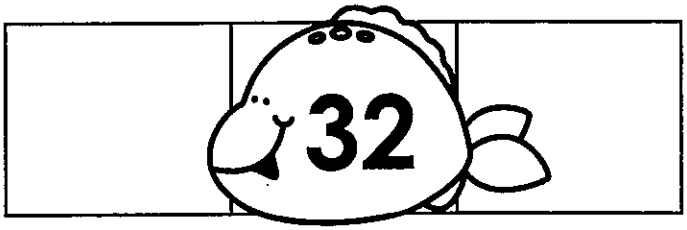

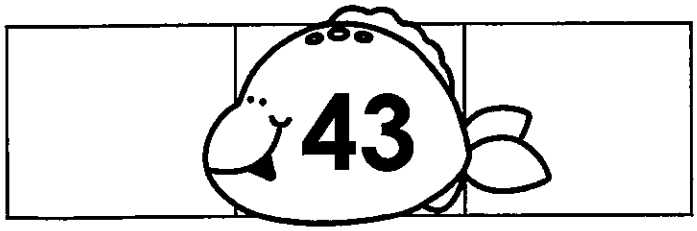

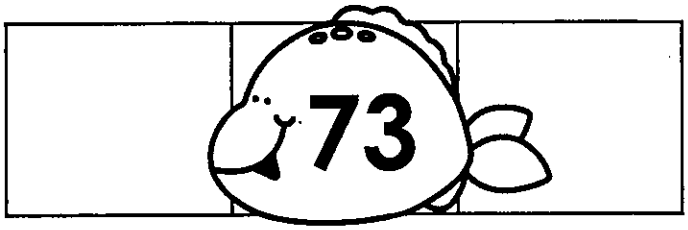

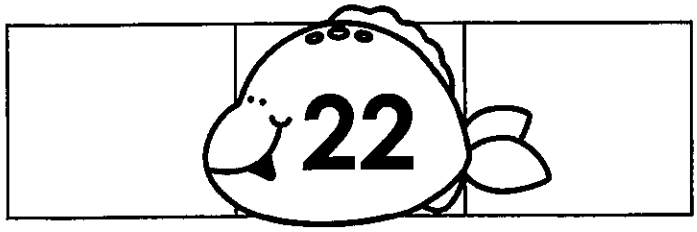

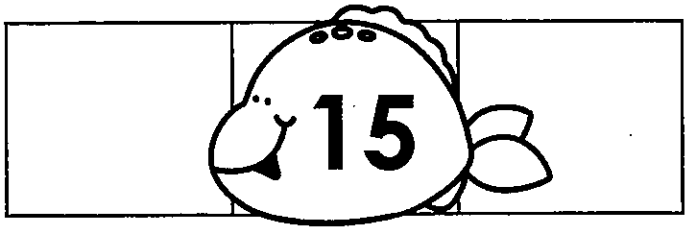

Write the number that is one more and one less.

name

©SIMPLY kinder

One Hundred Fingers

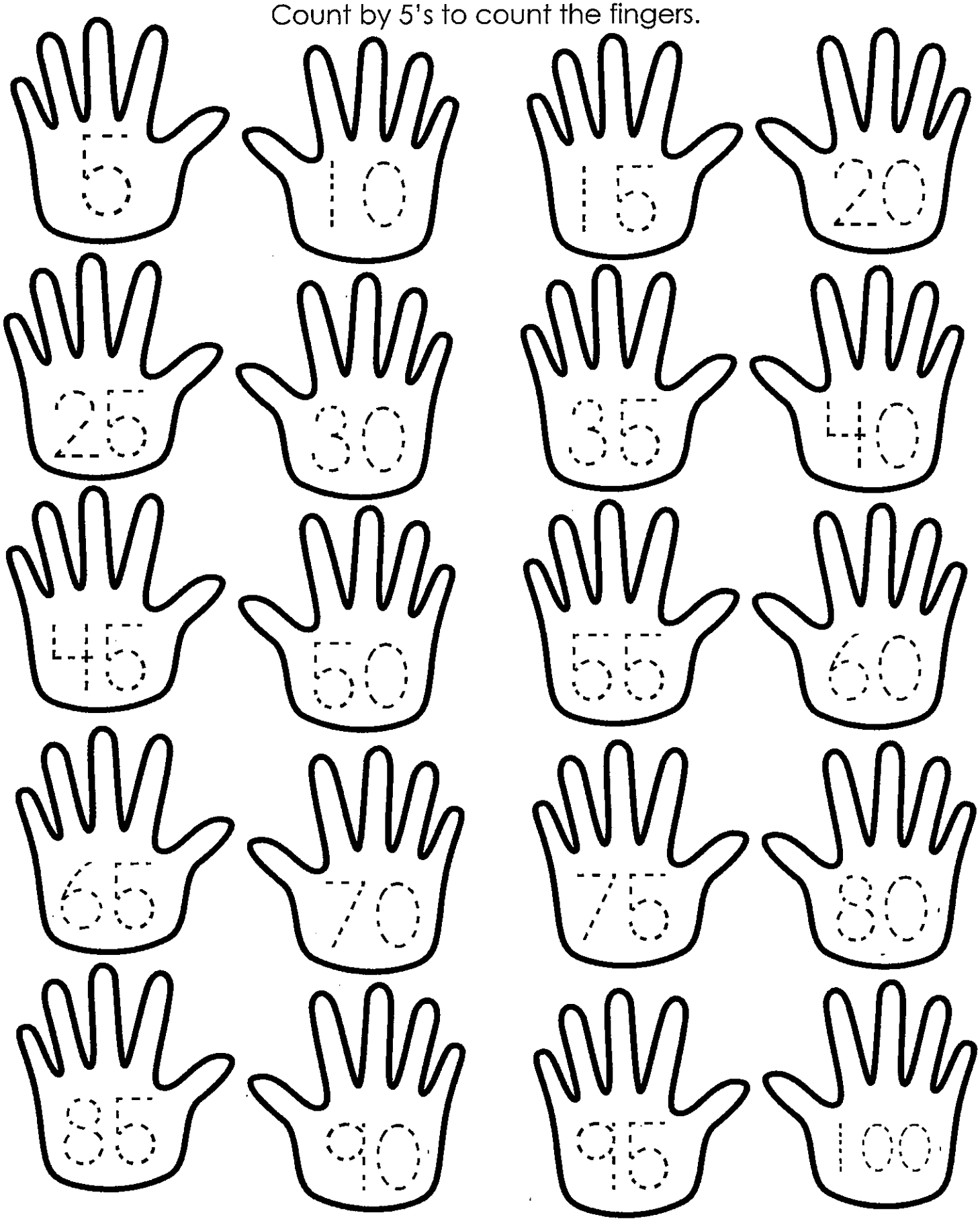

Count by 5's to count the fingers.

Name: _____

Singing Sharks Counting By Tens

Make the sharks sing with joy by completing each pattern below!

1) 10,20,30,40, _____

2) 10,20,30,40,50, _____

3) 10,20,30, _____, 50

4) 30,40,50,60, _____

5) 60,70,80,90, _____

6) _____, 20,30,40,50

7) 10, _____, 30,40,50

8) 10,20, _____, 40,50,60

9) 50,60,70,80, _____, 100

10) 50,60,70, _____, 90

Count (and write) by tens from 10-100 here:

©Amy Lynn Teaches

Name _____

Ladybug Addition

Directions: Count the spots on each wing of the ladybug and record in each square. Add the two numbers and write the sum.

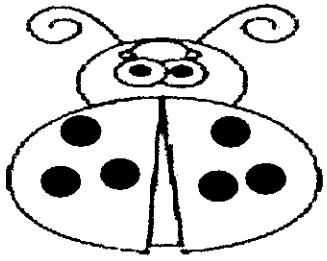

☐ + ☐ = ☐

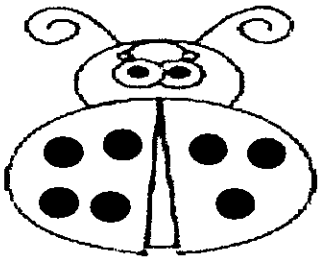

☐ + ☐ = ☐

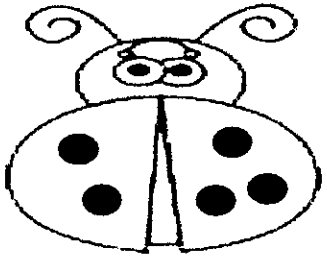

☐ + ☐ = ☐

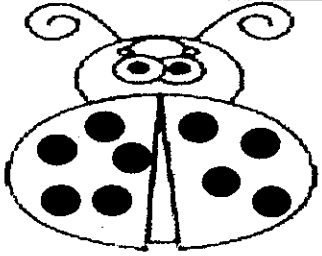

☐ + ☐ = ☐

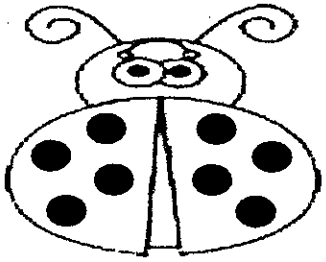

☐ + ☐ = ☐

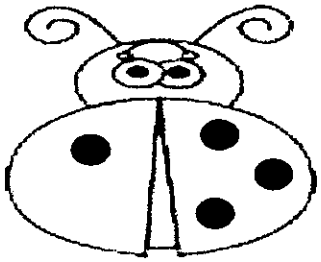

☐ + ☐ = ☐

Kidz Count 2014

name

©SIMPLY kinder

MAKING TEN FRIENDS

Use the ten frame to complete the addition statement.

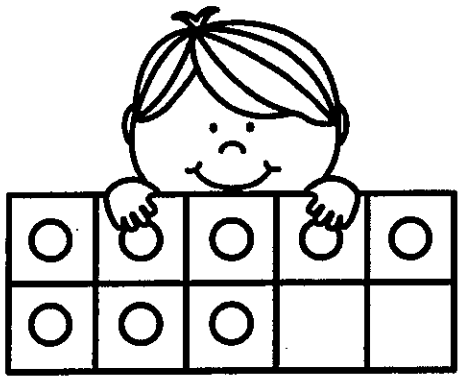

_____ + _____ = 10

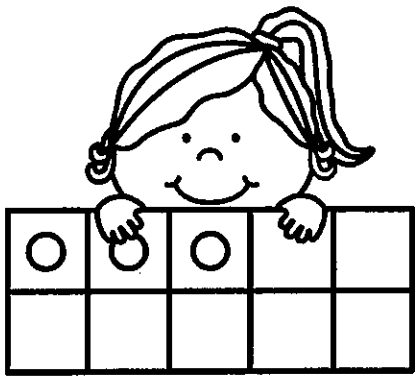

_____ + _____ = 10

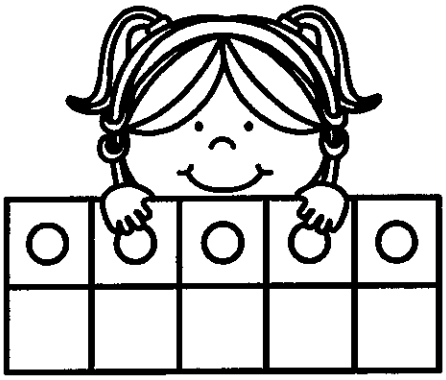

_____ + _____ = 10

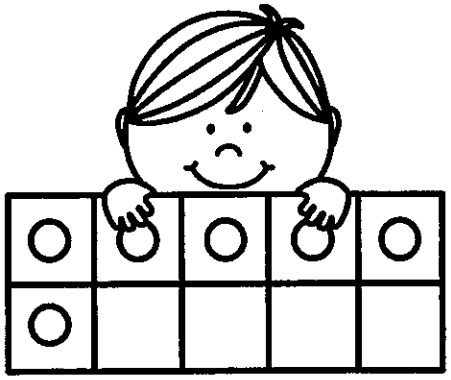

_____ + _____ = 10

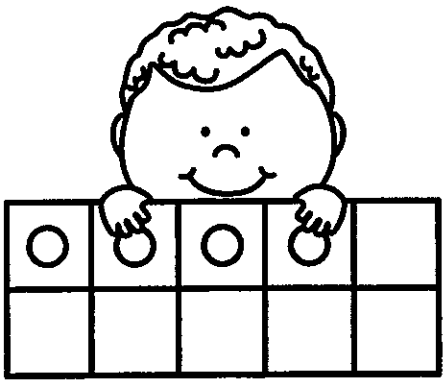

_____ + _____ = 10

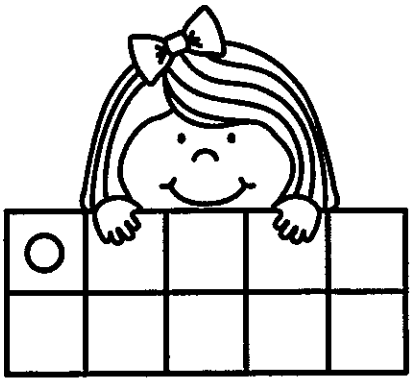

_____ + _____ = 10

POPSICLE SUBTRACTION

Solve the problems using the pictures.

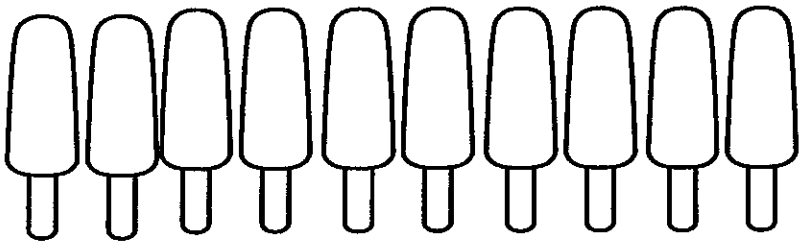

10 - 3 = ___

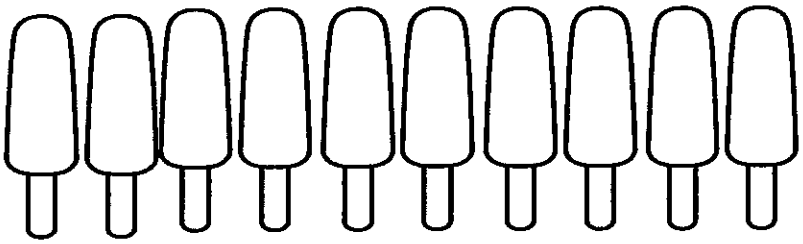

10 - 4 = ___

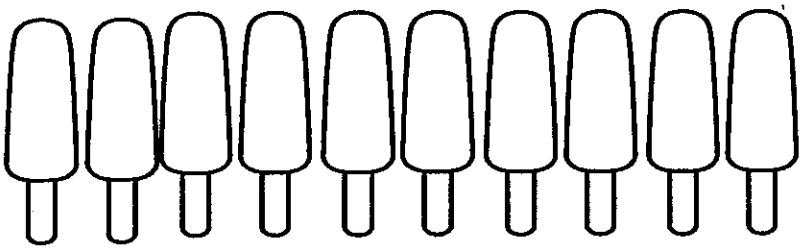

10 - 5 = ___

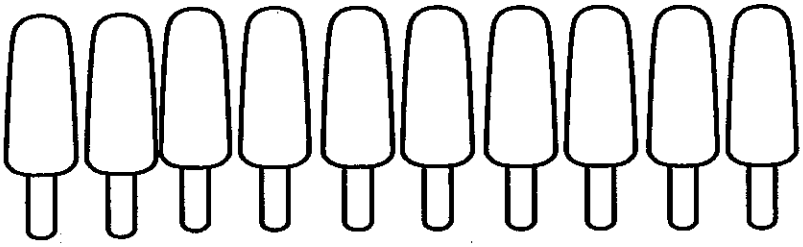

10 - 8 = ___

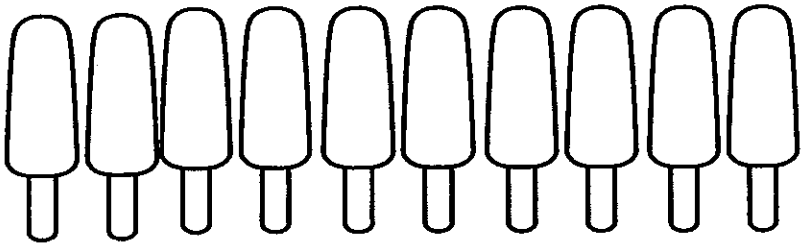

10 - 6 = ___

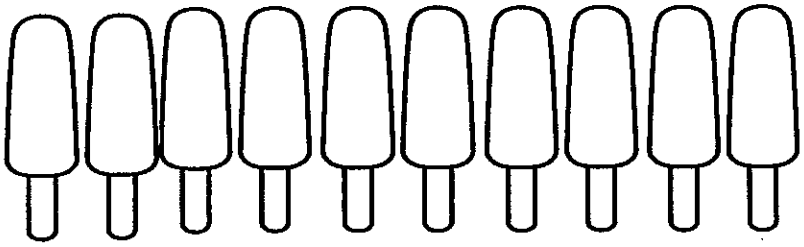

10 - 7 = ___

©SIMPLYkinder

name

Subtraction Within 10

DRINK YOUR WATER

Solve the problems using the pictures.

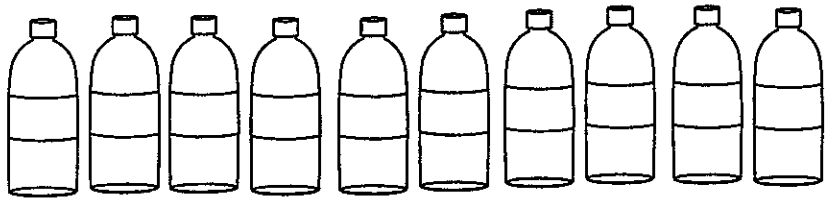

10 - 5 = ___

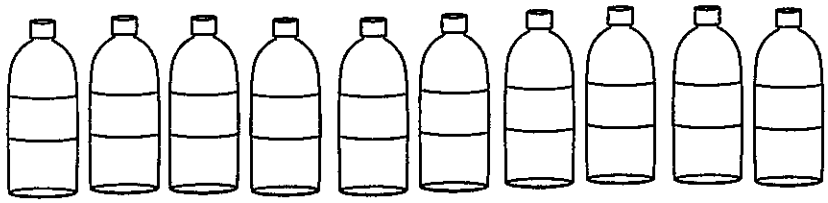

10 - 7 = ___

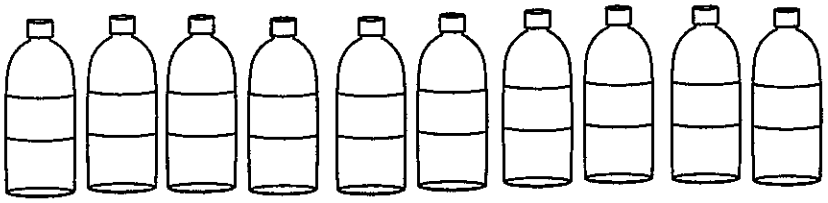

10 - 4 = ___

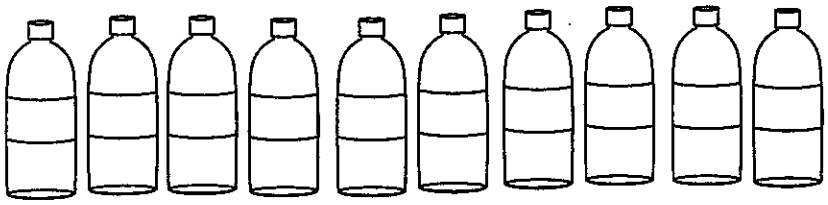

10 - 2 = ___

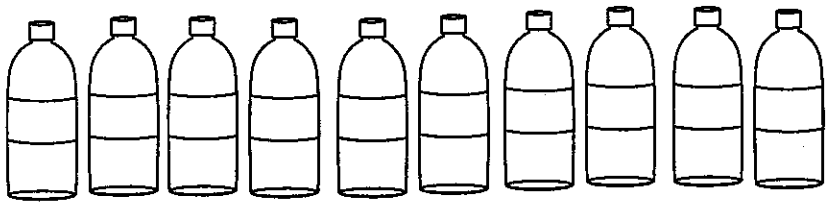

10 - 9 = ___

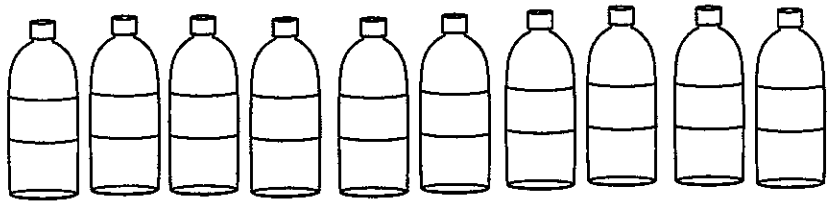

10 - 6 = ___

©SIMPLY Kinder